Name_____ Date_____

2012 Year 3 Optional SATs Test

Mathematics

Paper A for assessing at levels 2 to 3

1. Calculate 34 + 15

1 mark

2. One of these numbers does not belong in this set.
Cross (x) out the number that does not belong.

<u>Even Numbers</u>

22

16

13

8

10

1 mark

This pdf remains the intellectual property of satspapers.org

3.

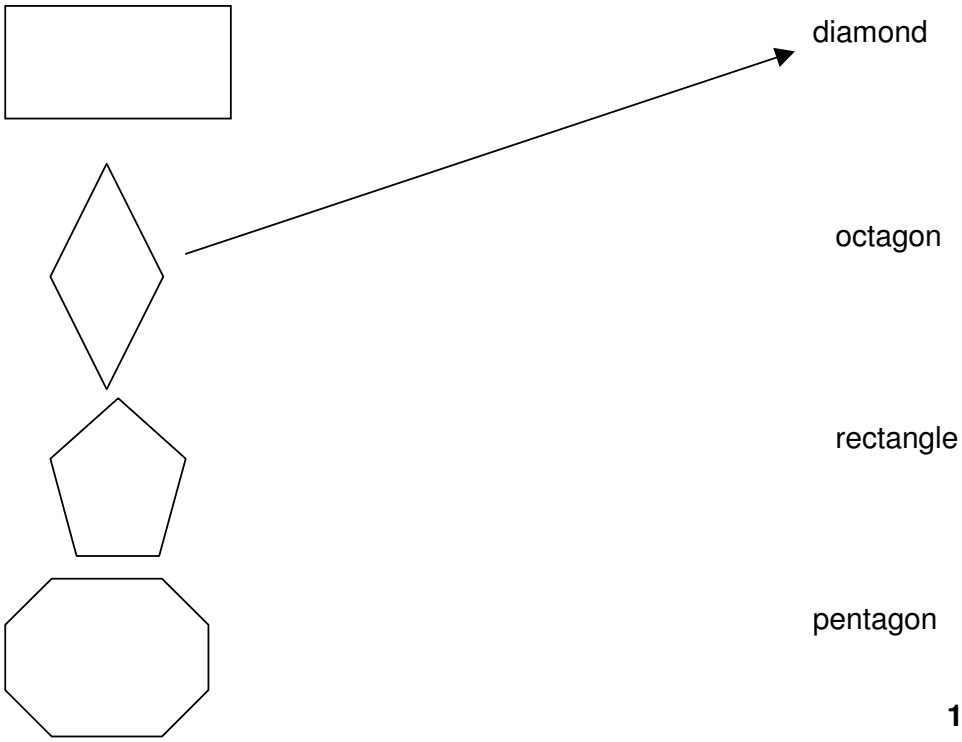

Match each shape to its name.
One is done for you.

1 mark

4.

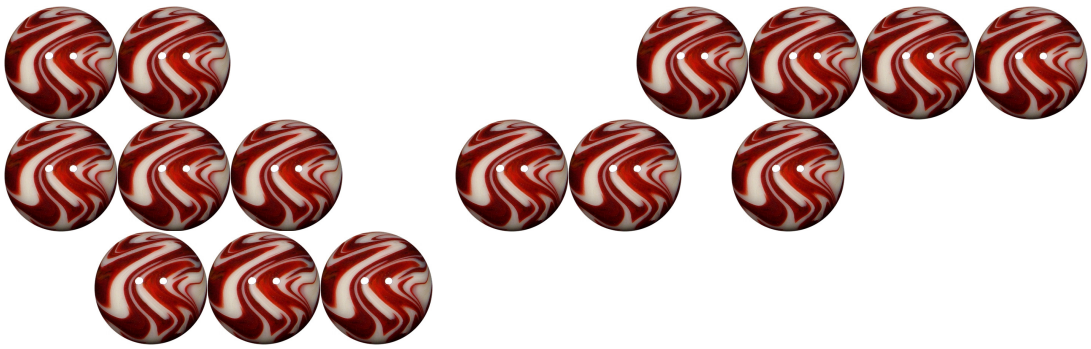

Some children share 15 marbles .

Each child gets 5 marbles. How many children are there?

children

1 mark

This pdf remains the intellectual property of satspapers.org

5. Emma wants to buy a packet of mints.
She gives the shopkeeper 36 pence
The shopkeeper says, 'You need 14 pence more to buy the mints. '
How much do the mints cost?

pence

1 mark

6. Calculate 48 - 26

1 mark

7.

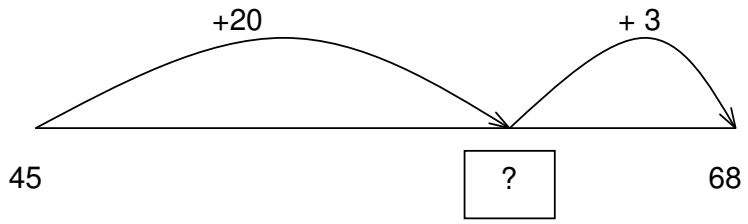

Thomas drew a number line to help him find the answer to 45 + 23.

What number is hidden under the card?

1 mark

This pdf remains the intellectual property of satspapers.org

8.

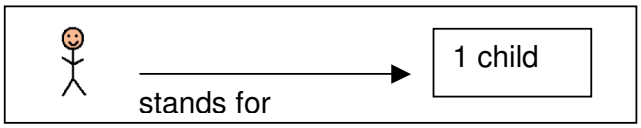

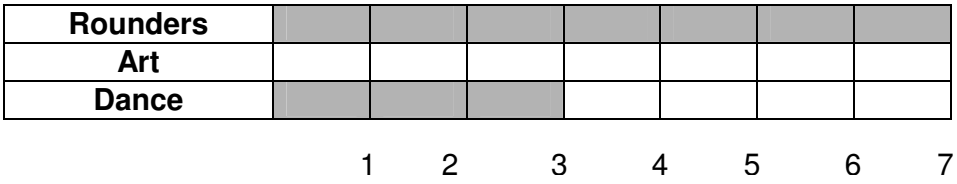

Some children in Class 3 are in clubs.

The table shows the club they are in.

Club	Number of children
Rounders	
Art	
Dance	

How many <u>more</u> children go to rounders than dance?

The graph should show the same <u>data</u> as the table.

Shade in the correct number of blocks for the art club.

The club we are in

2 marks

9. **Two of these numbers round to 60.**

Circle the <u>two</u> numbers.

54 **62** **57** **65**

1 mark

This pdf remains the intellectual property of satspapers.org

10.

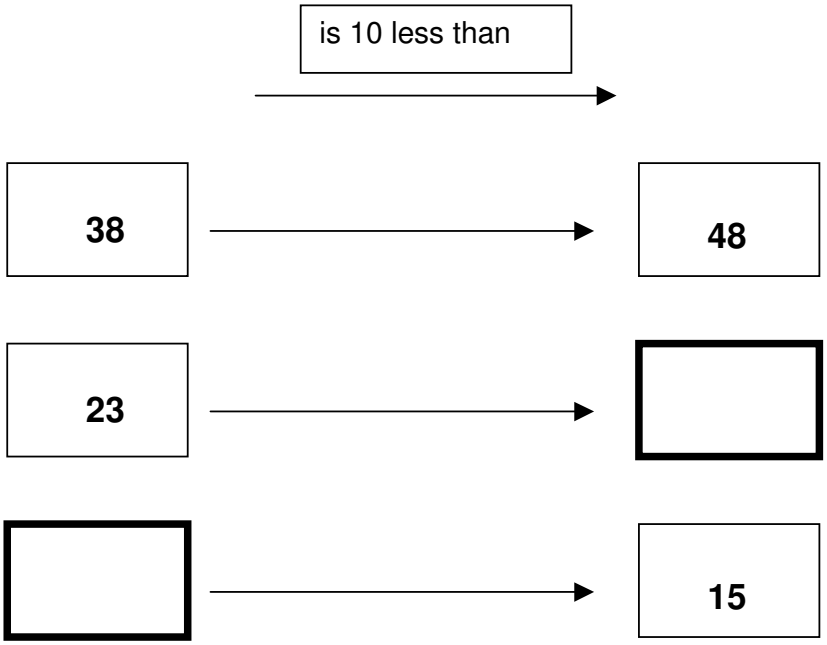

Write the missing numbers in the empty boxes.

2 marks

11.

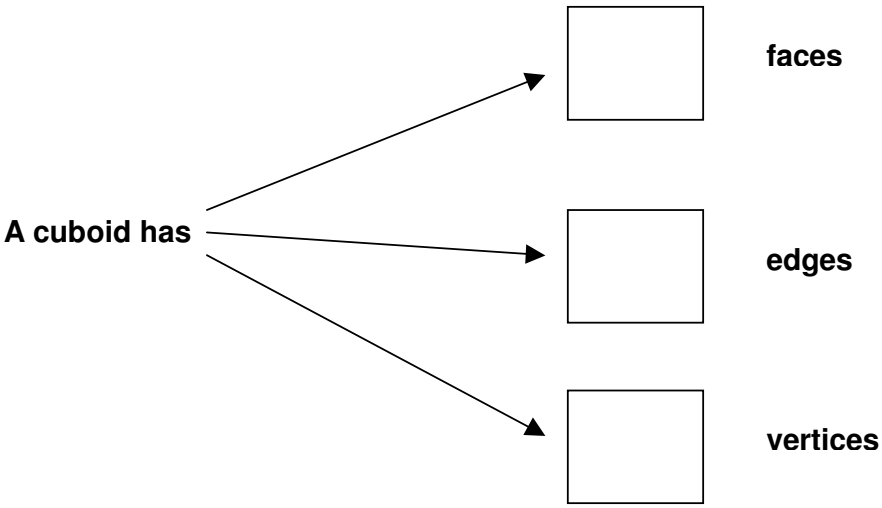

Write the correct number in each box.

12 8 6

1 mark

12.

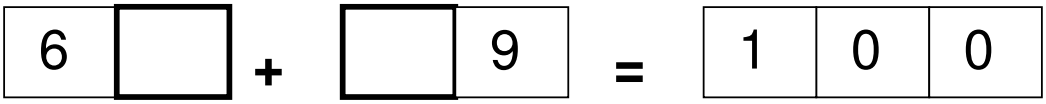

Write in the missing digits.

1 mark

This pdf remains the intellectual property of satspapers.org

13.

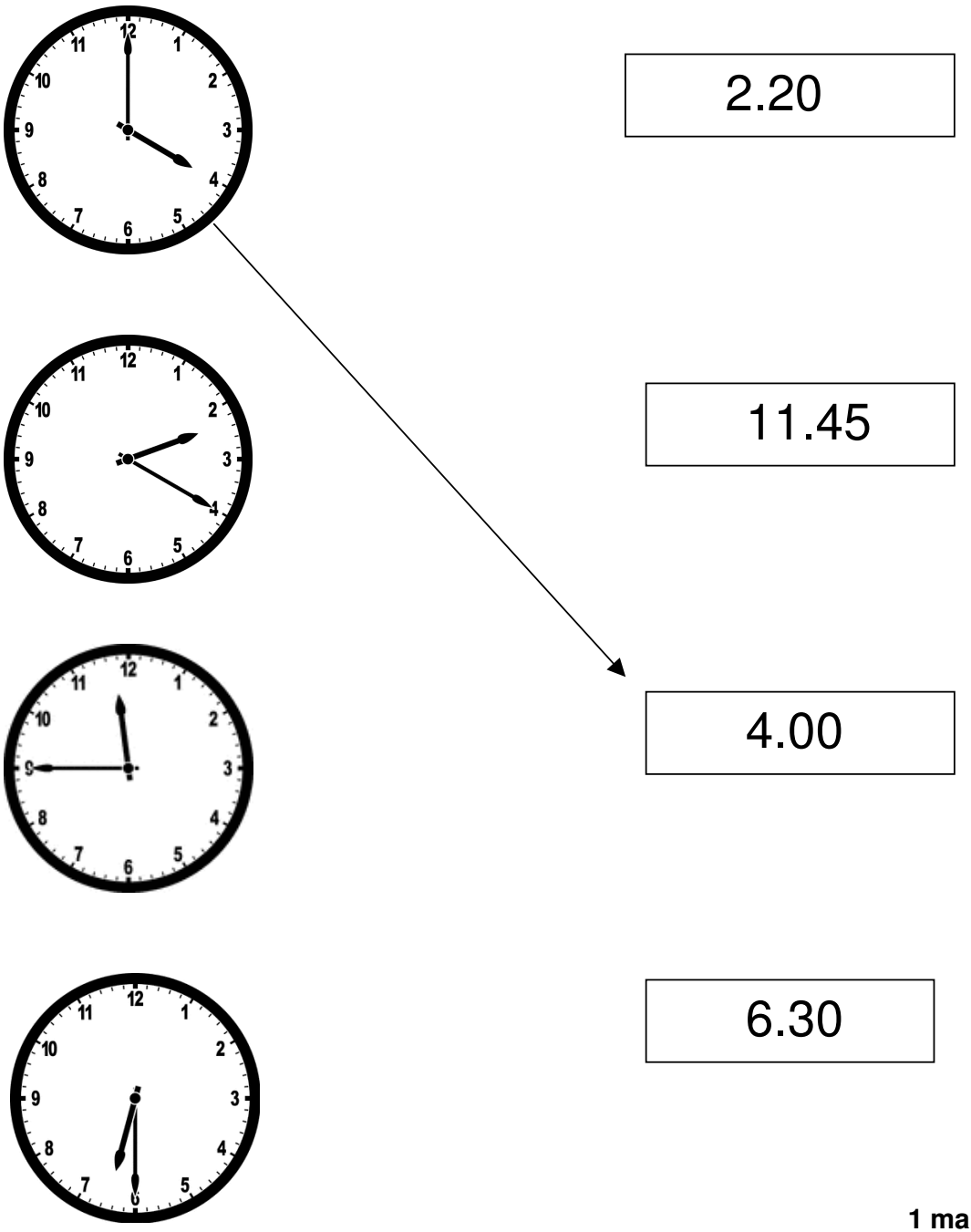

Match the clocks to the correct time.

One has been done for you.

1 mark

This pdf remains the intellectual property of satspapers.org

14. **Harry and Bert are counting their toy cars.**

Harry has 50 cars.

Bert has 19 cars.

How many more cars does Harry have than Bert?

cars

1 mark

15. **Write these numbers in order**

230 203 233 223 260

smallest **largest**

1 mark

16. **Calculate 23 x 3**

1 mark

This pdf remains the intellectual property of satspapers.org

17.

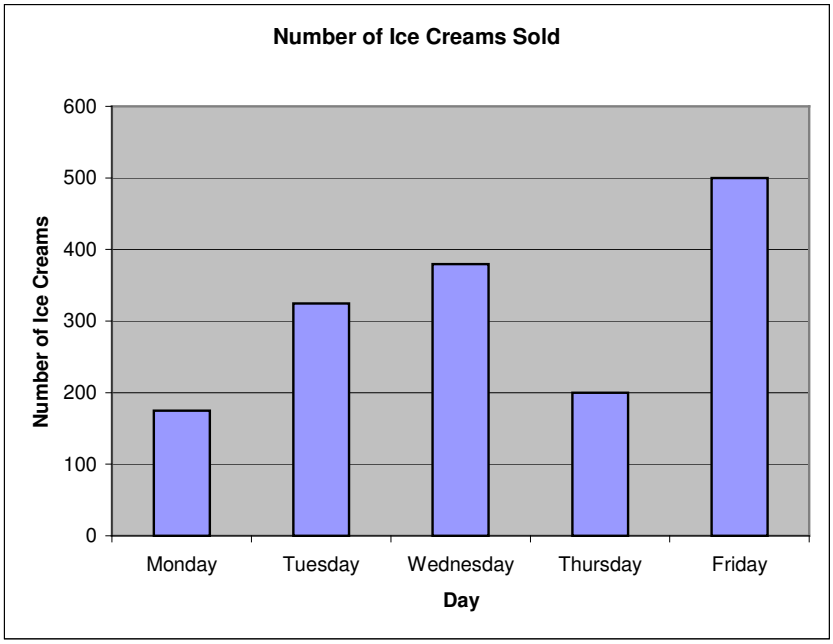

This graph shows the number of ice creams sold from Monday to Friday.

On which days were between 300 and 400 ice creams sold?

_____and _____

1 mark

This pdf remains the intellectual property of satspapers.org

18.

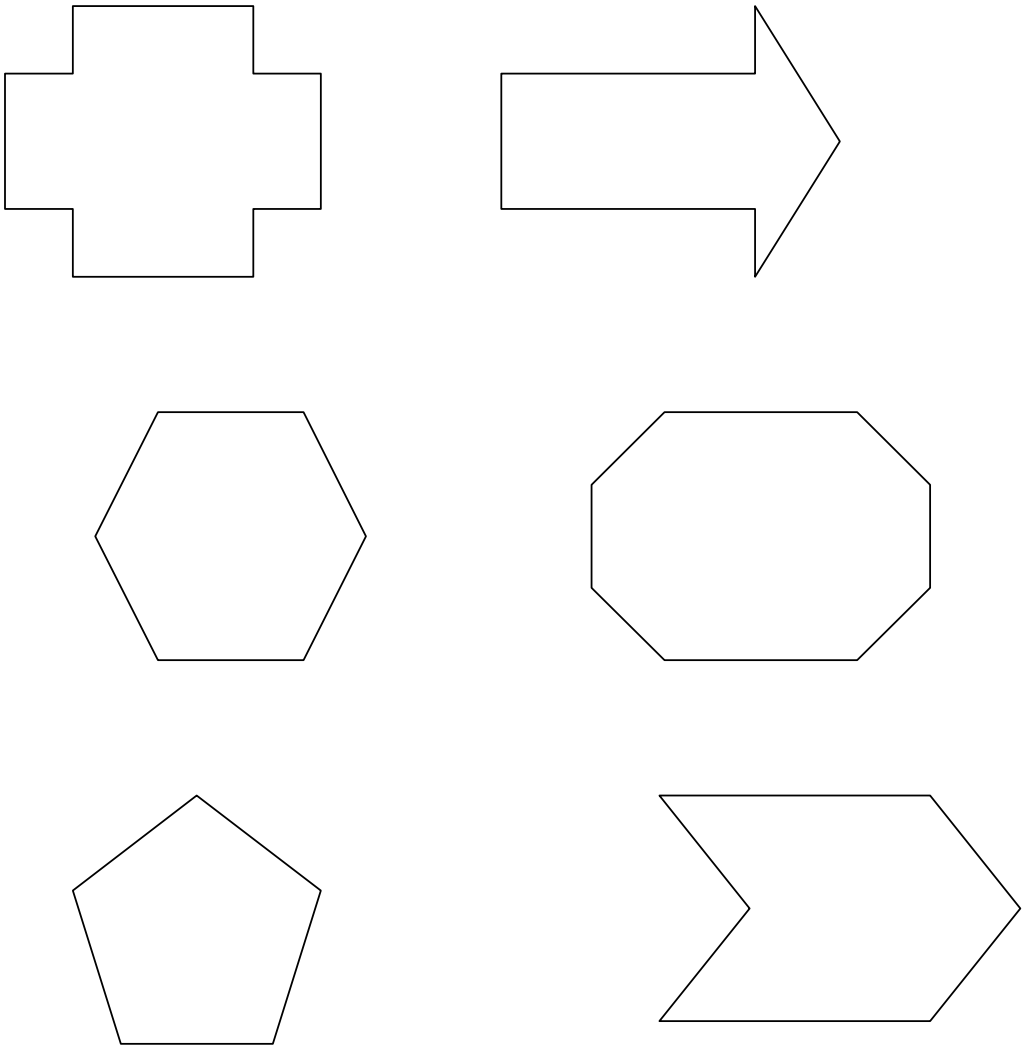

Here are some shapes.

Two of them are hexagons. Put a tick on the hexagons.

1 mark

This pdf remains the intellectual property of satspapers.org

19.

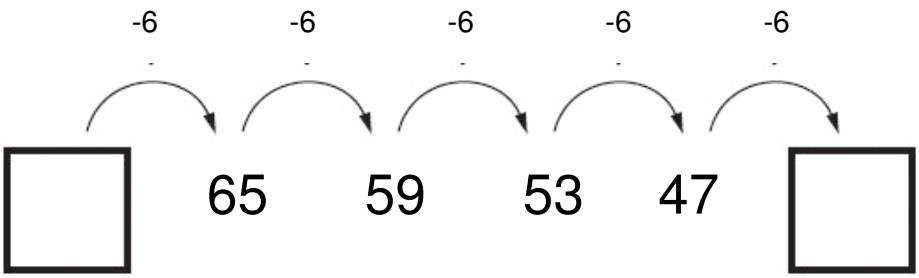

Write the two missing numbers in this sequence.

1 mark

20.

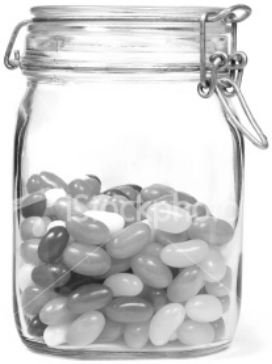

Jack has a jar <u>half full</u> of sweets. There are 85 sweets.

Estimate how many sweets Jack will have when the jar is full.

Circle the best estimate.

85 105 175 205 305

1 mark

21.

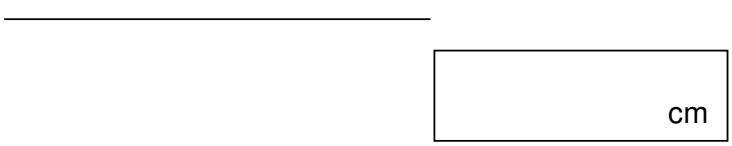

Measure the line. Use a ruler.

1 mark

22. Complete the table.

Shape	Number of right angles
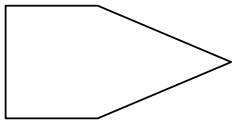	.....
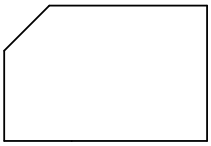	.....

1 mark

23.

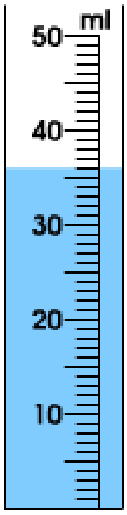

Here is a measuring cylinder.

How much water is in it?

_____ml

1 mark

24.

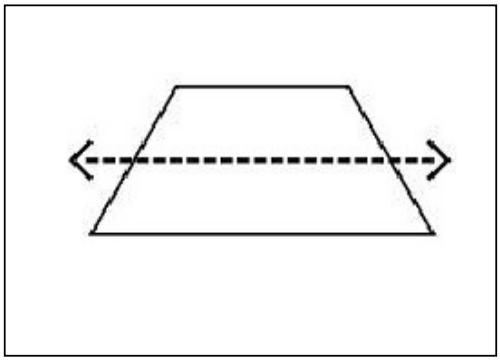

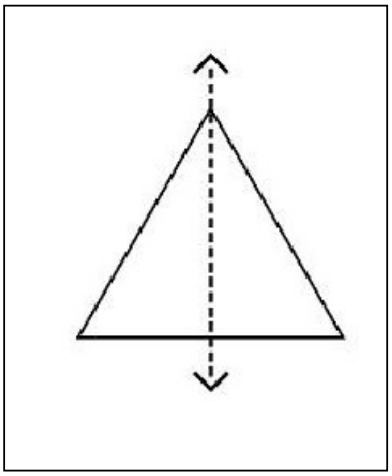

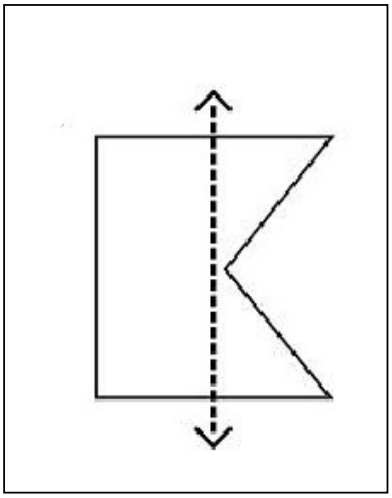

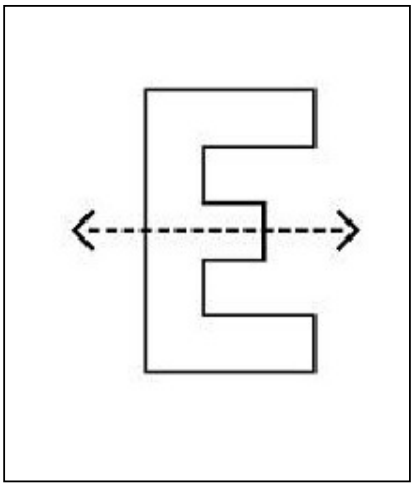

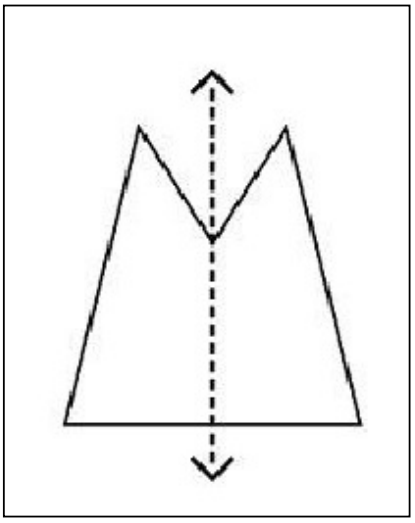

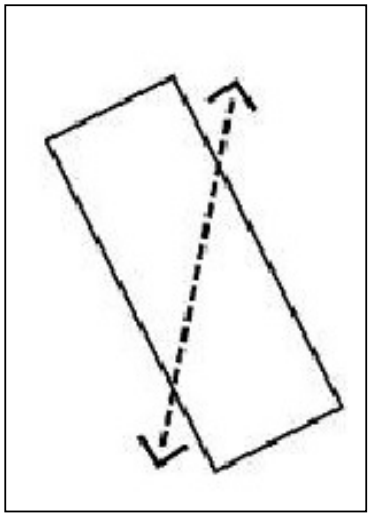

Is the dotted line on each shape a line of symmetry?

Write yes or no on each shape.

1 mark

This pdf remains the intellectual property of satspapers.org

25. Emily has these digit cards.

5	1	8

She makes different 2-digit numbers with them.

Write all the two digit numbers she can make.

2 marks

This pdf remains the intellectual property of satspapers.org

26. 80 children voted for their favourite flavour crisps.

Favourite flavour crisps	Number of children
Cheese and Onion	18
Salt and Vinegar	17
Prawn Cocktail	
Beef	12
Ready Salted	20
Total	80

Complete the table.

Now look at each sentence below.
Put a tick if it is true.
Put a cross if it is not true.

Six more children voted for the Salt and Vinegar than for Beef. ☐

Ready Salted crisps were more popular than Cheese and Onion. ☐

$\frac{1}{4}$ of the children voted for Ready Salted. ☐

2 marks

This pdf remains the intellectual property of satspapers.org

27. Lucy saved five 10p coins and fifteen 5p coins.
How much money did she save?

Show how you worked it out.

£

2 marks

28.

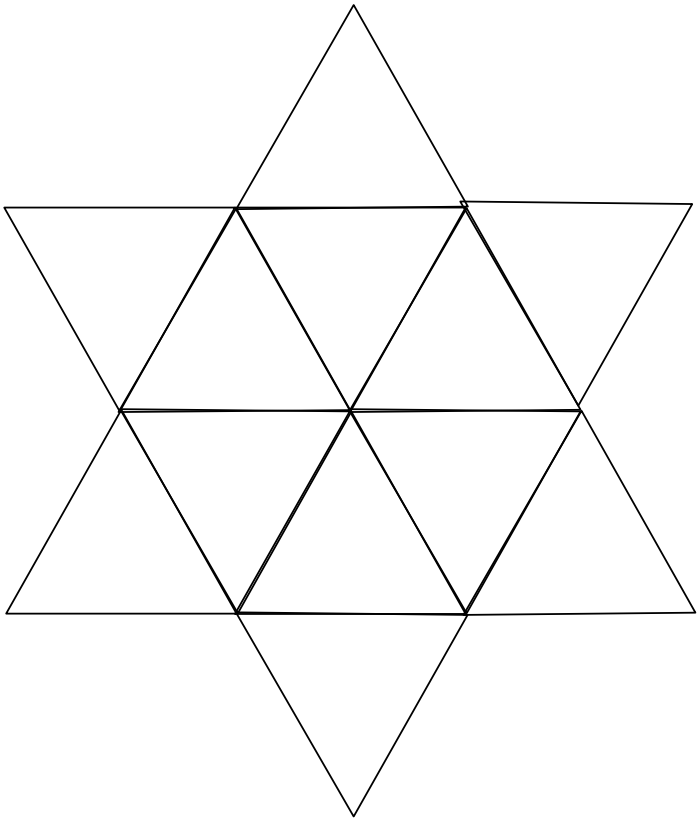

Shade a quarter of this shape.

1 mark

This pdf remains the intellectual property of satspapers.org

29. Write in the missing number.

230 + ☐ + 50 = 500

1 mark

30. Circle the <u>two</u> fractions which have the same value.

$\frac{3}{5}$ $\frac{1}{2}$ $\frac{3}{4}$

$\frac{2}{7}$ $\frac{3}{6}$

1 mark

This pdf remains the intellectual property of satspapers.org